Year 1 Spring 2 Maths Activity Mat 6

Section 1

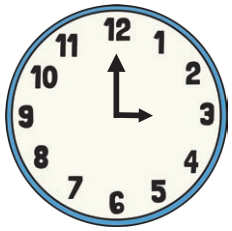

What time is shown?

Section 2

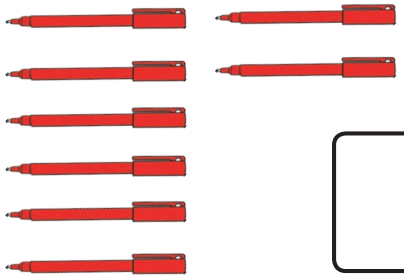

Group the pens into 2s. How many groups do you have?

Section 3

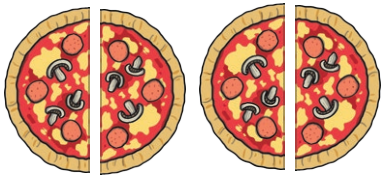

How many halves are there?

Section 4

Make the lowest number you can with the cards. You can only use each card once.

5 1 8

Section 5

90 - 30 - 20 =

Section 6

What is the underlined digit worth?

<u>2</u>7

Section 7

Which day comes after Wednesday?

Section 8

Draw a triangle in this box, using a ruler.

REGENT STUDIES
Focused education on life's walk!
www.regentstudies.com

Year 1 Spring 2 Maths Activity Mat 6 Answers

Section 1

What time is shown?

3 o'clock

Section 2

Group the pens into 2s. How many groups do you have?

4

Section 3

How many halves are there?

4

Section 4

Make the lowest number you can with the cards. You can only use each card once.

5 **1** **8**

158

Section 5

90 - 30 - 20 =

40

Section 6

What is the underlined digit worth?

<u>2</u>7

20

Section 7

Which day comes after Wednesday?

Thursday

Section 8

Draw a triangle in this box, using a ruler.

Triangle drawn.

REGENT STUDIES
Focused education on life's walk!
www.regentstudies.com

Year 1 Spring 2 Maths Activity Mat 6

Section 1

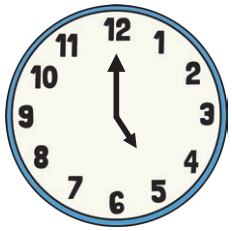

What time is shown?

Section 2

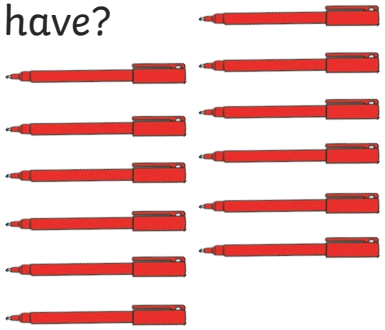

Group the pens into 2s. How many groups do you have?

Section 3

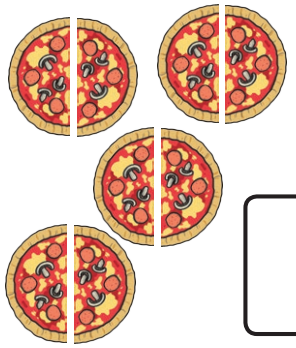

How many halves are there?

Section 4

Make the lowest number you can with the cards. You can only use each card once.

6 9 5

Section 5

140 – 40 – 50 =

Section 6

What is the underlined digit worth?

<u>4</u>1

Section 7

What day is two days after Monday?

Section 8

Draw a triangle with one 2cm side in this box, using a ruler.

REGENT STUDIES
Focused education on life's walk!
www.regentstudies.com

Year 1 Spring 2 Maths Activity Mat 6 Answers

Section 1

What time is shown?

5 o'clock

Section 2

Group the pens into 2s. How many groups do you have?

6

Section 3

How many halves are there?

8

Section 4

Make the lowest number you can with the cards. You can only use each card once.

6 **9** **5**

569

Section 5

140 – 40 – 50 =

50

Section 6

What is the underlined digit worth?

<u>4</u>1

40

Section 7

What day is two days after Monday?

Wednesday

Section 8

Draw a triangle with one 2cm side in this box, using a ruler.

Triangle drawn with one side measuring 2cm.

Year 1 Spring 2 Maths Activity Mat 6

Section 1

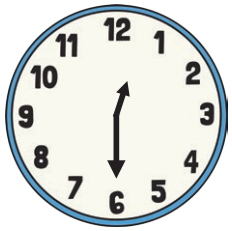

What time is shown?

Section 2

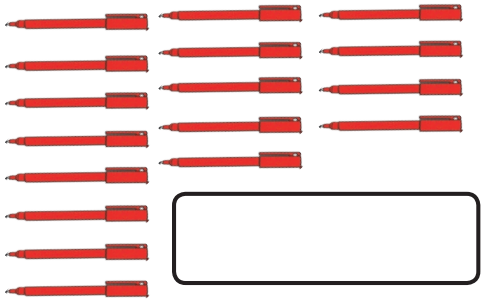

Group the pens into 2s. How many groups do you have?

Section 3

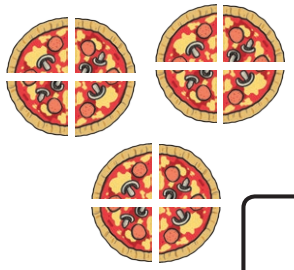

How many quarters are there?

Section 4

Make the lowest number you can with the cards. You can only use each card once.

2 **7** **1** **8**

Section 5

230 – 100 – 70 =

Section 6

What is the underlined digit worth?

5<u>8</u>7

Section 7

What day is four days after Friday?

Section 8

Draw a triangle with one side measuring 3cm side and one side measuring 2cm in this box, using a ruler.

REGENT STUDIES
Focused education on life's walk!
www.regentstudies.com

Year 1 Spring 2 Maths Activity Mat 6 Answers

Section 1

What time is shown?

half past 12

Section 2

Group the pens into 2s. How many groups do you have?

8 remainder 1

Section 3

How many quarters are there?

12

Section 4

Make the lowest number you can with the cards. You can only use each card once.

2 **7** **1** **8**

1278

Section 5

230 – 100 – 70 =

60

Section 6

What is the underlined digit worth?

5<u>8</u>7

80

Section 7

What day is four days after Friday?

Tuesday

Section 8

Draw a triangle with one side measuring 3cm side and one side measuring 2cm in this box, using a ruler.

Triangle drawn with a side measuring 2cm and a side measuring 3cm.

REGENT STUDIES
Focused education on life's walk!
www.regentstudies.com